REVIEW: Using a Protractor

Name _____

Key Concept and Vocabulary

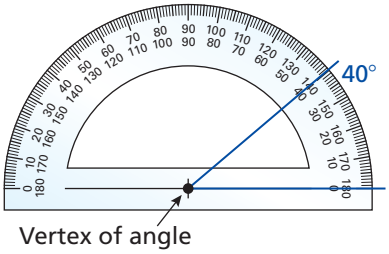

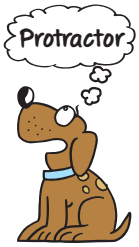

Visual Model

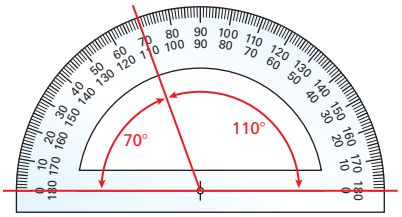

Protractors have 2 sets of numbers in opposite directions. When in doubt as to which to use, think "*Should this angle be greater than or less than than 90°?*"

Skill Example

1.

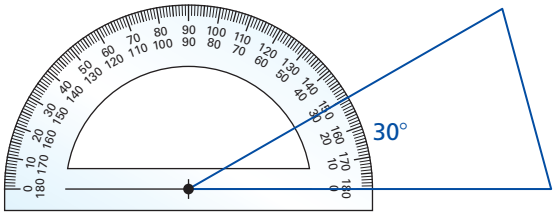

Measure an angle in a triangle.

Application Example

2.

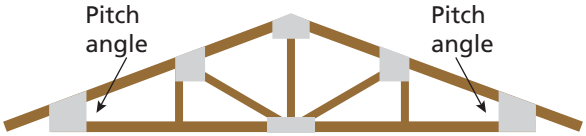

Measure the pitch angle of the roof.

The angle is about 20°.

PRACTICE MAKES *PURR*-FECT™

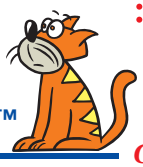

Check your answers at BigIdeasMath.com.

Draw an angle that has the given degree measure.

3. 35°

Vertex of angle

4. 60°

Vertex of angle

Measure each angle of the triangle. Check that the total is 180°.

5.

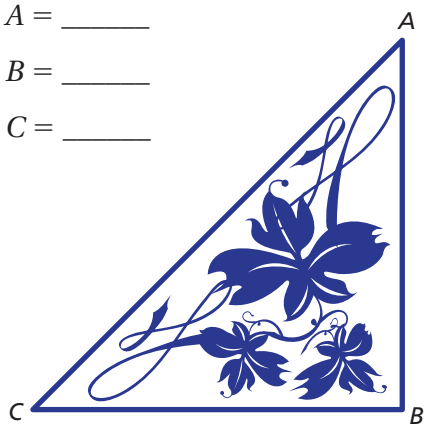

$A =$ _____

$B =$ _____

$C =$ _____

6.

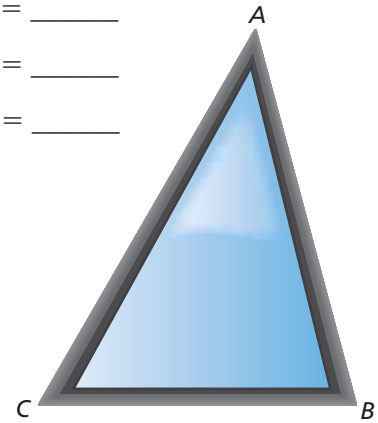

$A =$ _____

$B =$ _____

$C =$ _____

Copyright © Big Ideas Learning, LLC