REVIEW: Using a Compass

Name _____

Key Concept and Vocabulary

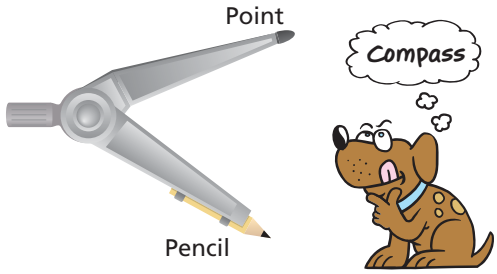

Visual Model

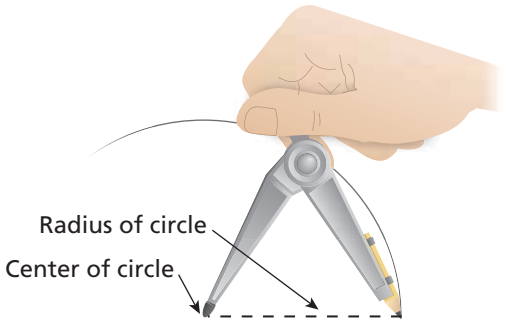

Drawing a circle

Skill Example

1. Copy the segment.

a.

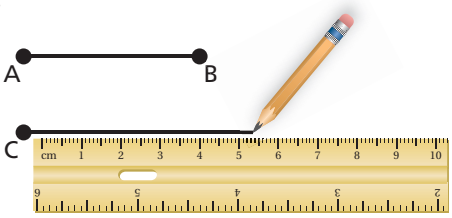

b.

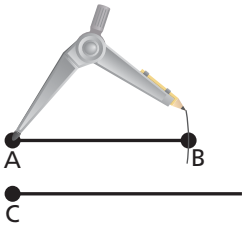

c.

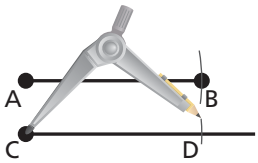

AB and *CD* have the same length.

PRACTICE MAKES *PURR*-FECT™

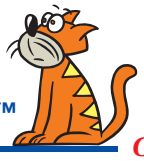

Check your answers at BigIdeasMath.com.

Use a straightedge and compass to copy the segment.

2.

3.

4. Draw a circle that has a radius of 3 centimeters.

5.

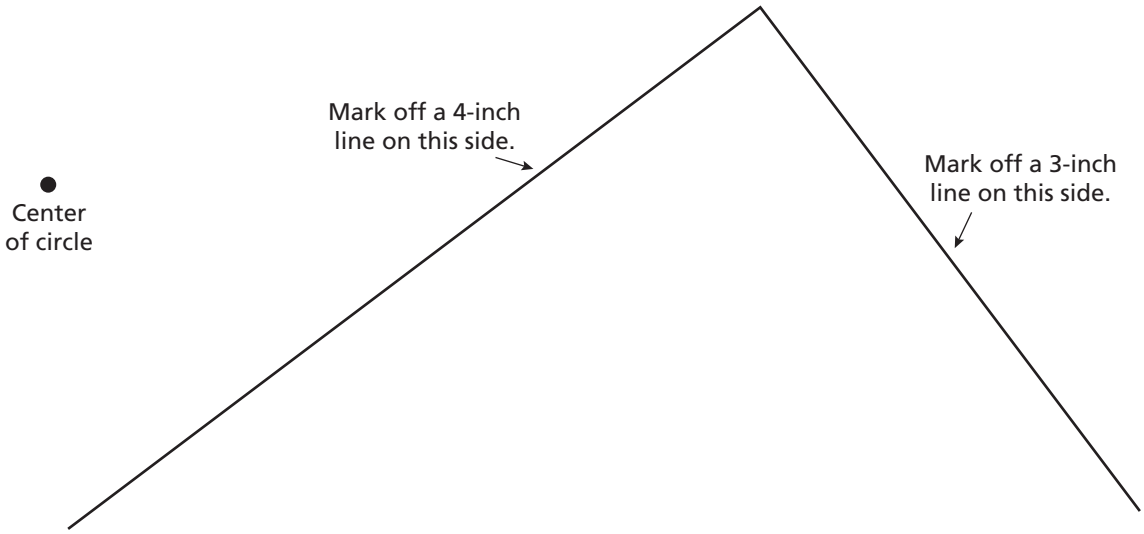

Set the compass to a length of 1 inch. Complete the triangle so that it has sides of 4 inches, 3 inches, and 5 inches.

Copyright © Big Ideas Learning, LLC