REVIEW: Bar Graphs

Name _____

Key Concept and Vocabulary

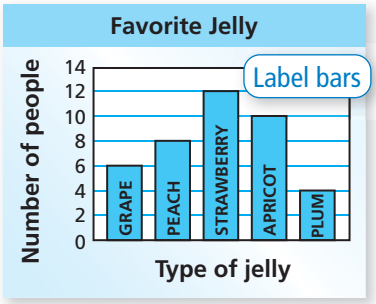

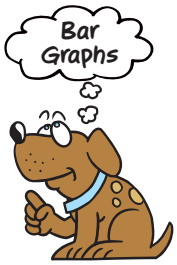

Visual Model

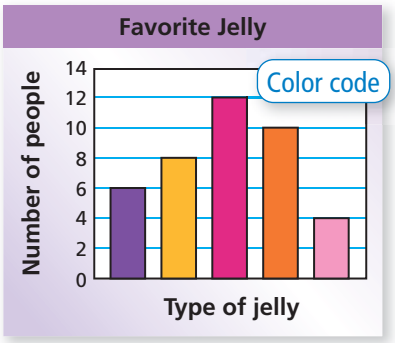

Favorite Jellies

- Grape 6
- Peach 8
- Strawberry 12
- Apricot 10
- Plum 4

Skill Example

1.

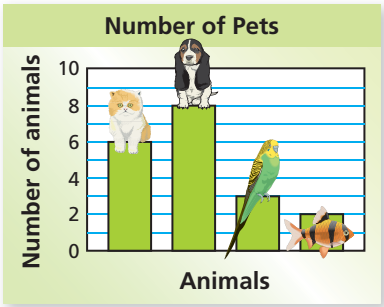

Data

   Cats 6

   Dogs 8

   Birds 3

   Fish 2

Application Example

2.

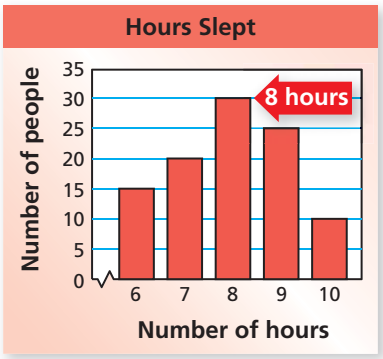

How many people said they slept 8 hours a night?

   30 people

PRACTICE MAKES *PURR*-FECT™

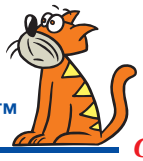

Check your answers at BigIdeasMath.com.

Draw a bar graph for the data. Label each part of the graph.

3.

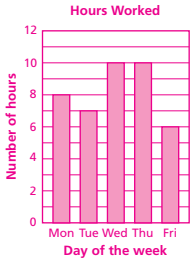

Hours Worked:
   Mon: 8, Tue: 7, Wed: 10, Thu: 10, Fri: 6

4.

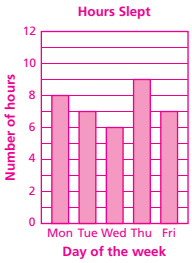

Hours Slept:
   Mon: 8, Tue: 7, Wed: 6, Thu: 9, Fri: 7

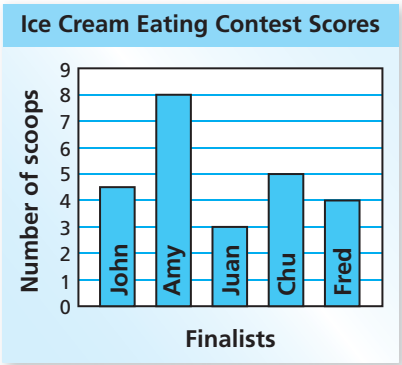

CONTEST **A class held an ice cream eating contest. The finalist scores are shown in the bar graph.**

5. How many scoops did John eat? $4\frac{1}{2}$
6. How many scoops did Amy eat? 8
7. How many scoops did Juan eat? 3
8. How many scoops did Chu eat? 5
9. How many scoops did Fred eat? 4

Copyright © Big Ideas Learning, LLC