# REVIEW: Bar Graphs

Name _____

## Key Concept and Vocabulary

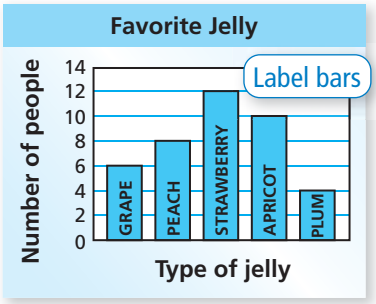


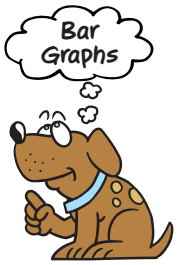


## Visual Model

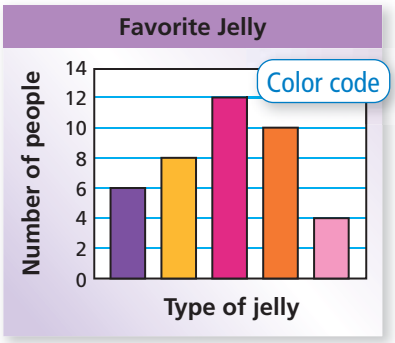

**Favorite Jellies**

- Grape 6
- Peach 8
- Strawberry 12
- Apricot 10
- Plum 4

## Skill Example

1.

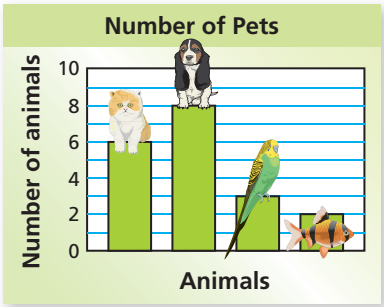

**Data**

   Cats 6

   Dogs 8

   Birds 3

   Fish 2

## Application Example

2.

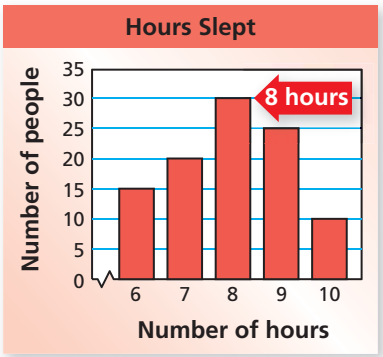

How many people said they slept 8 hours a night?

   30 people

## PRACTICE MAKES *PURR*-FECT™

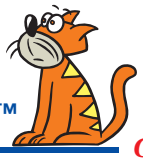

*Check your answers at BigIdeasMath.com.*

**Draw a bar graph for the data. Label each part of the graph.**

3. Hours Worked:
   Mon: 8, Tue: 7, Wed: 10, Thu: 10, Fri: 6

4. Hours Slept:
   Mon: 8, Tue: 7, Wed: 6, Thu: 9, Fri: 7

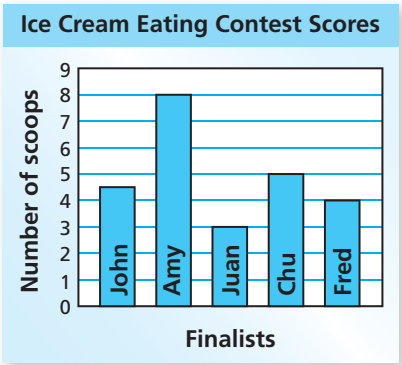

**CONTEST** **A class held an ice cream eating contest. The finalist scores are shown in the bar graph.**

5. How many scoops did John eat? _____

6. How many scoops did Amy eat? _____

7. How many scoops did Juan eat? _____

8. How many scoops did Chu eat? _____

9. How many scoops did Fred eat? _____

Copyright © Big Ideas Learning, LLC