REVIEW: Circle Graphs

Name _____

Key Concept and Vocabulary

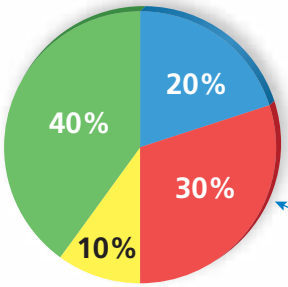

Percents add up to 100%.

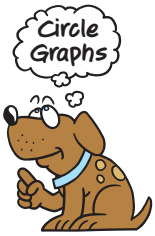

Visual Model

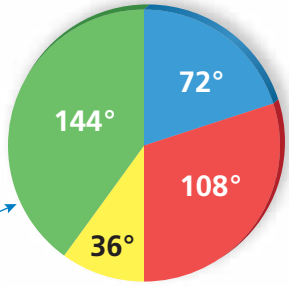

Degrees add up to 360°.

Skill Example

1.

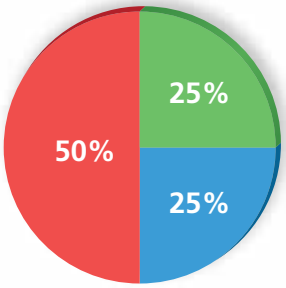

Data: 15, 15, 30

Angles:

$\frac{15}{60} = 25\% \longrightarrow 90°$

$\frac{30}{60} = 50\% \longrightarrow 180°$

Application Example

2.

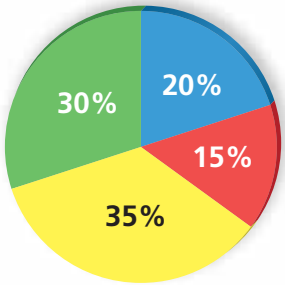

200 people were asked their favorite color. How many said blue?

20% of 200 = 40

40 people said "blue."

PRACTICE MAKES *PURR*-FECT™

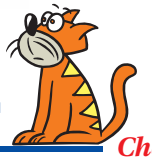

Check your answers at BigIdeasMath.com.

Draw a circle graph for the data. Label each part of the graph.

3.

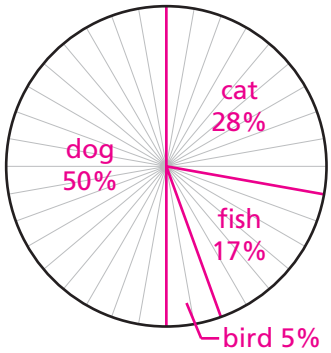

Favorite Pet: dog 9, cat 5, fish 3, bird 1

4.

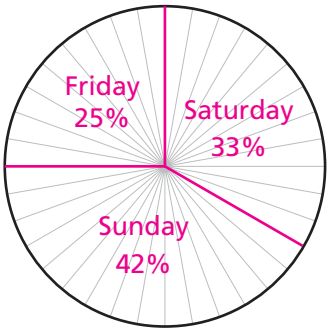

Favorite Day: Friday 9, Saturday 12, Sunday 15

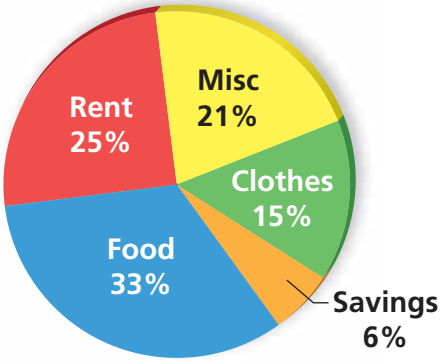

BUDGET **A family is making a monthly budget. Its total take-home pay for a month is $2400.**

5. How much is budgeted for food? $792

6. How much is budgeted for miscellaneous? $504

7. How much is budgeted for rent? $600

8. How much is budgeted for clothes? $360

9. How much is budgeted for savings? $144

Copyright © Big Ideas Learning, LLC