REVIEW: Adding and Subtracting Integers

Name _____

Key Concept and Vocabulary

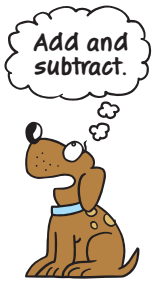

terms sum

$6 + (-2) = 4$

$7 - (-3) = 10$

terms difference

Visual Model

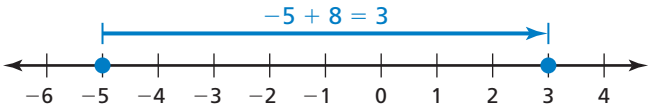

To add a positive number, move to the *right*.

To subtract a positive number, move to the *left*.

Skill Examples

1. $5 + (-3) = 5 - 3 = 2$
2. $5 - (-2) = 5 + 2 = 7$
3. $-2 + 4 = 2$
4. $-3 - (-2) = -3 + 2 = -1$
5. $8 - (-3) = 8 + 3 = 11$

To subtract, change the sign and add.

Application Example

6. The temperature is 8°F in the morning and drops to −5°F in the evening. What is the difference between these temperatures?

$8 - (-5) = 8 + 5$

$= 13$

The difference is 13 degrees.

PRACTICE MAKES *PURR*-FECT™

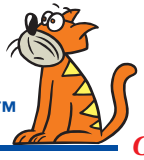

Check your answers at BigIdeasMath.com.

Find the sum or difference.

7. $-2 + 3 =$ 1
8. $-4 - 5 =$ −9
9. $8 - 2 =$ 6
10. $8 - (-2) =$ 10
11. $-4 - (-1) =$ −3
12. $-5 + (-5) =$ −10
13. $4 - (-8) =$ 12
14. $4 - 8 =$ −4
15. $-4 + (-6) =$ −10
16. $-4 - (-6) =$ 2
17. $10 - 13 =$ −3
18. $13 - (-10) =$ 23

Write the addition or subtraction shown by the number line.

19.

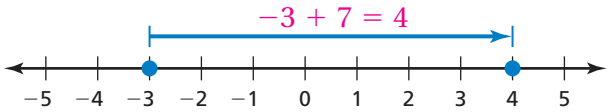

20.

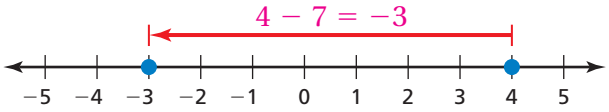

21. **TEMPERATURE** The temperature is 16°F in the morning and drops to −15°F in the evening. What is the difference between these temperatures? 31 degrees

22. **SUBMARINE** A submarine is 450 feet below sea level. It descends 300 feet. What is its new position? Show your work.

750 feet below sea level; $-450 - 300 = -750$

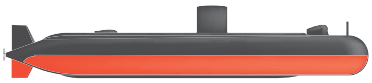

Copyright © Big Ideas Learning, LLC